THE UNIVERSITY OF AKRON
Theoretical and Applied Mathematics

Calculus I

Test 1

Exam Record	
Page 1 _____	/ 43 pts
Page 2 _____	/ 42 pts
Page 3 _____	/ 47 pts (12 pts + 35 pts)
Page 4 _____	/ 15 pts
Total: _____	/ 147 pts
Grade: _____	

Name: _____

SID: _____

D. P. Story, Spring 2017

Calculus I | Test 1 | Name: _____
Spring 2017 | | D. P. Story

Part I. (97 points) Solve each of the problems without error. If you make an error, points will be subtracted from your total score.

(5^{pts}) **1.** This is an example of a objective question, the student fills in his/her response in the space below.

(5^{pts}) **2.** An example of a fill-in question: It is well known that _____ and _____ are jointly credited as the founders of modern calculus.

($2^{\text{pts}}_{\text{ea.}}$) **3.** *True* or *False*. No justification needed.

(a) _____ If triangles have 4 sides, then all monkeys are green. Now is the time for all good men to come to the aid of their country.

(b) _____ $1 + 1 = 3$ iff $\sqrt{2}$ is a rational number. Now is the time for all good men to come to the aid of their country.

(c) _____ $(\forall x)(\exists y)(xy > 1)$ (x, y real numbers). Now is the time for all good men to come to the aid of their country.

(d) _____ $(\forall x)(\exists y)(\forall z)(z(x + y) > 0)$, ($x$, y, and z real numbers).

(15^{pts}) **4.** Here is an example of a auto calculate problem. It takes the optional argument '`[\auto]`'. You specify the points associated with each part using the `\PTs` command.

(a) (10 pts) This a hard one!

(b) (5 pts) This one is "half" as hard.

(10^{pts}) **5.** Select the correct answer for each of the following multiple choice. There is only one correct answer.

(a) (6 pts) In what year did Columbus sail the ocean blue?

☐ 1490 ☐ 1491

☐ 1492 ☐ 1493

(b) (4 pts) In what year did Columbus sail the ocean blue?

☐ 1490

☐ 1491

☐ 1492

☐ 1493

43 pts

(5pts) **6.** Which of the following best describes Augustin Cauchy?

- ☐ He developed the Calculus while his University was closed for the plague.
- ☐ Given credit for first using the functional notation $f(x)$.
- ☐ He created the "bell-shaped curve" and first used the method of least squares.
- ☐ He first formulated a precise definition of the limit and continuity of a function.
- ☐ Gave a rigorous definition of the definite integral—an integral that now bears his name.
- ☐ His notation for the derivative and the integral is used even to this day.

(5pts) **7.** Which of the following are primary colors?

☐ Blue ☐ Green ☐ Yellow ☐ Orange ☐ Red

(5pts) **8.** This is a question worth 5 points.

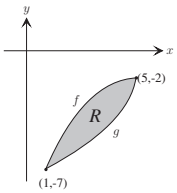

(7pts) **9.** This is a question worth 7 points.

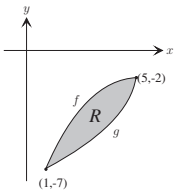

(10pts ea.) **10.** Answer each of the following questions.

(a)

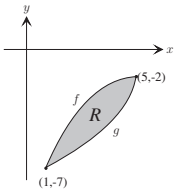

This is a question.

(b) This is a question.

42 pts

(12pts) **11.** Solve each of the following. Work on the back of page 2.

(a) This is a question. Be sure you don't make any error, I'm watching.

(b) This is a question.

(c) This is a question.

(d) This is a question.

Part II. (50 points) The following is a short review of previously mastered material.

(5pts) **1.** This is a question.

(7pts) **2.** This is a question.

(8pts) **3.** This is a question.

(5pts) **4.** This is a question.

(10pts) **5.** This is a question.

35 pts

(5pts) **6.** This is a question.

(10pts) **7.** This is a question.

15 pts